




How Many Are There?

(Circle the number below the items)



2

4

6

3

1



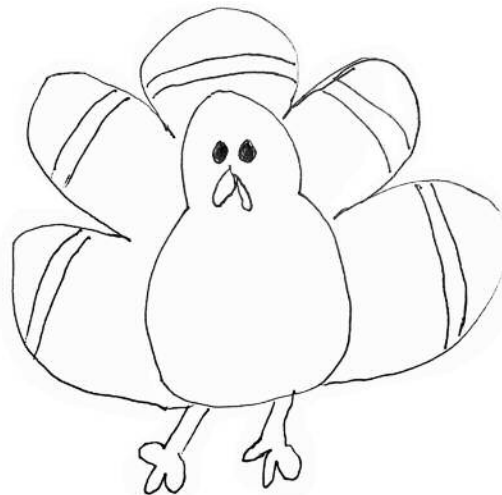
1

7

5

8

2



1

4

9

10

2